Zwillinge

Die Muster in zwei von vier Quadraten sind identisch.
Welche sind es? Sie dürfen die Quadrate auch drehen.

Aufgabe A:

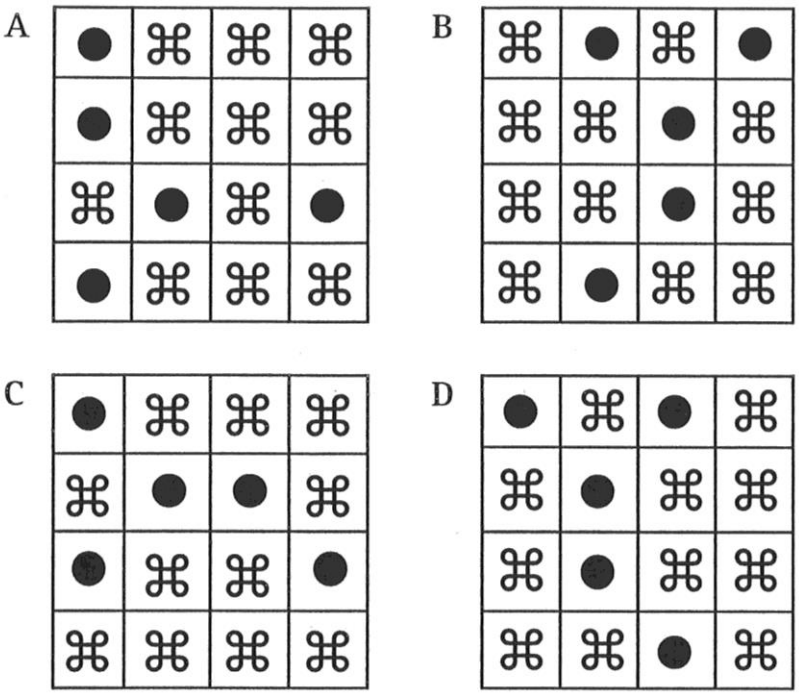

Aufgabe B:

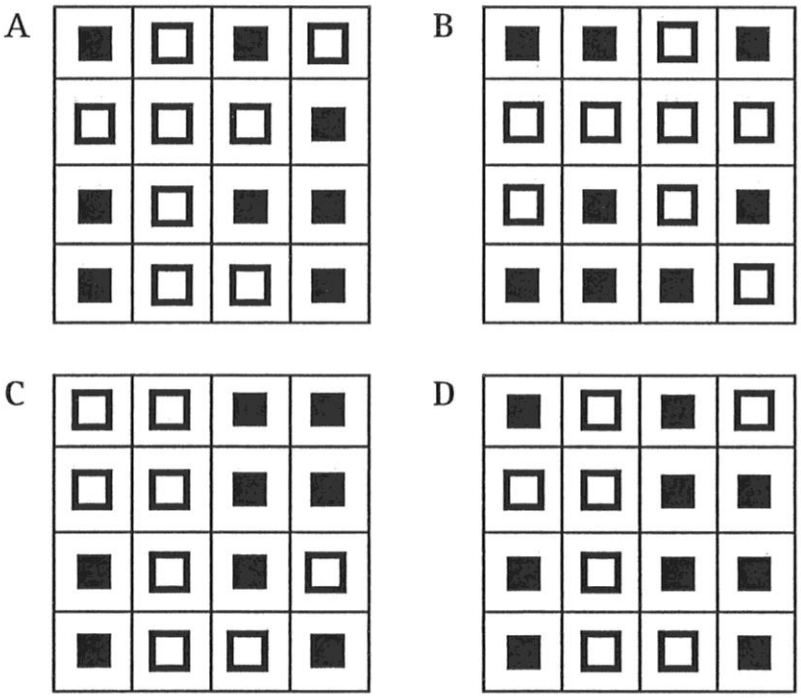

© SelbA-Aktiv für ALLE zuhause
Zur Verfügung gestellt von SelbA während der Corona-Ausgangsbeschränkung

Lösung:
Aufgabe A: B und C
Aufgabe B: A und B

© SelbA-Aktiv für ALLE zuhause
Zur Verfügung gestellt von SelbA während der Corona-Ausgangsbeschränkung